Name: _____ Skill: Graphing

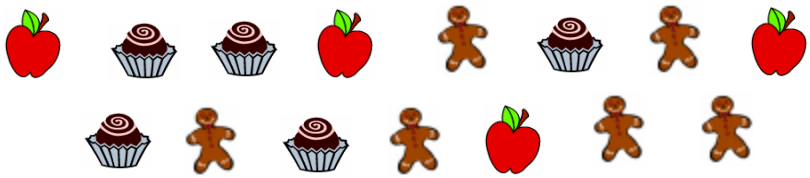

Look at the picture.

How many 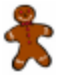 ? _____

How many 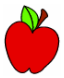 ? _____

How many 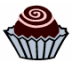 ? _____

Graph your results.

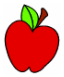									
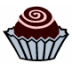									
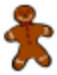									

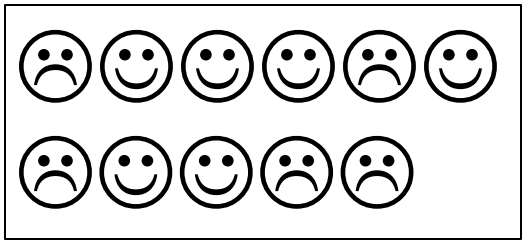

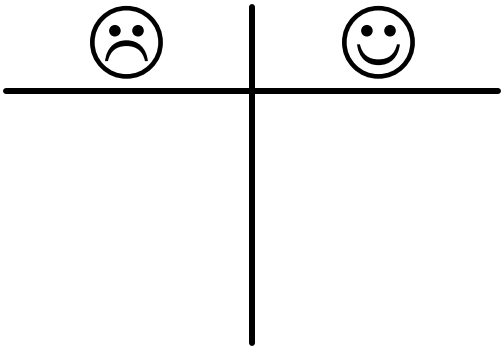

Draw tally marks to count how many ☹ and ☺ are in the picture.

How many ☹ ? _____

How many ☺ ? _____